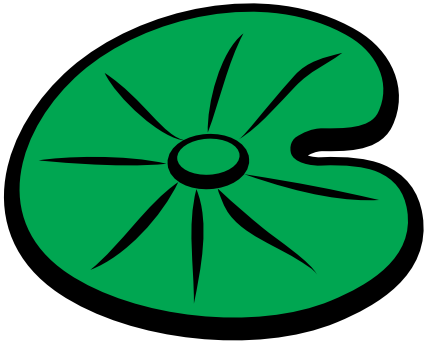

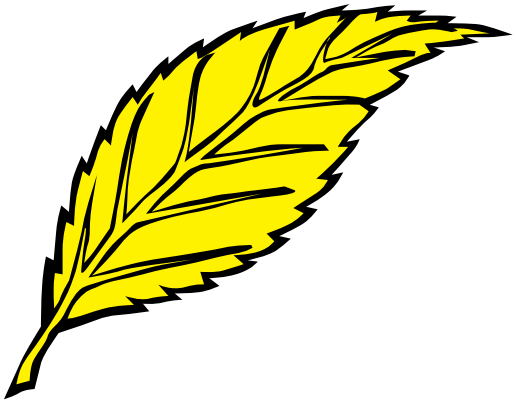

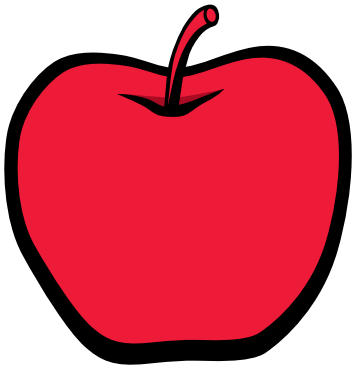

1

Match worms by color to each picture.

LEARNING RESOURCES®

www.LearningResources.com

© Learning Resources, Inc.

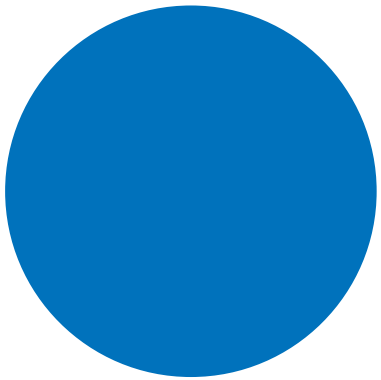

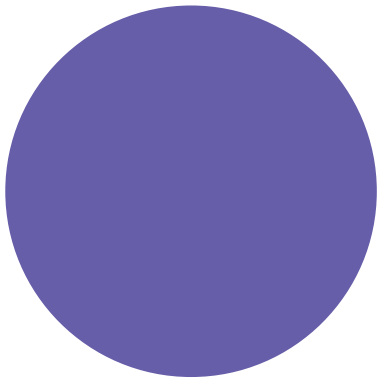

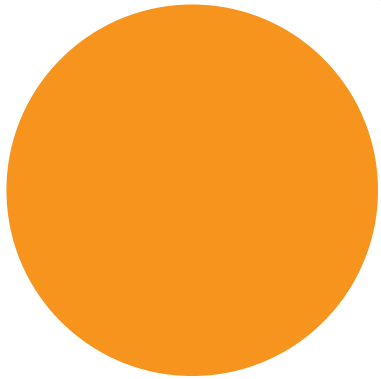

2

Sort the worms by the following colors.

LEARNING RESOURCES®

www.LearningResources.com

© Learning Resources, Inc.

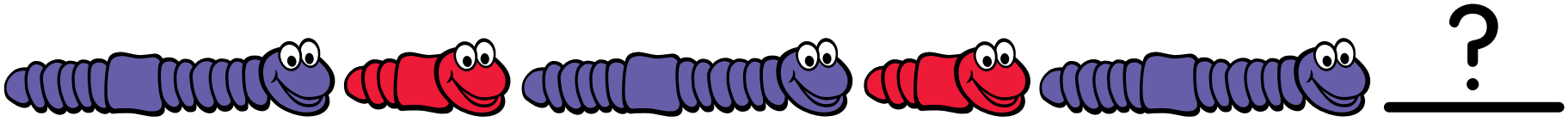

3

Finish the pattern.

_____?

LEARNING RESOURCES®

www.LearningResources.com

© Learning Resources, Inc.

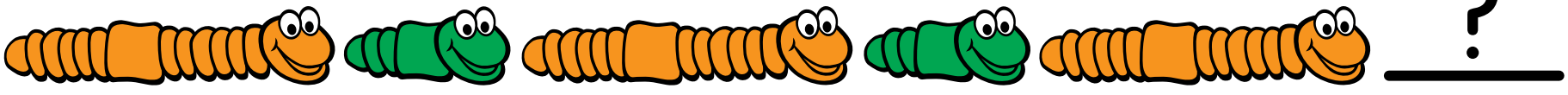

4

Finish the pattern.

_____?

LEARNING RESOURCES®

www.LearningResources.com

© Learning Resources, Inc.

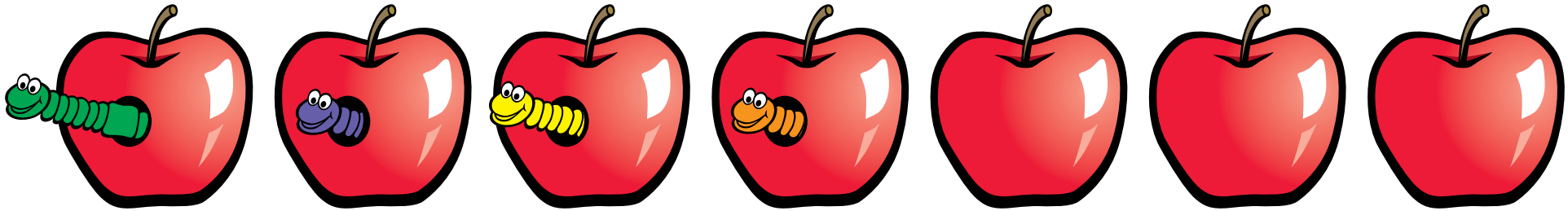

5

How many apples are there? How many apples have a worm?
How many apples do not have a worm?

LEARNING RESOURCES®

www.LearningResources.com

© Learning Resources, Inc.

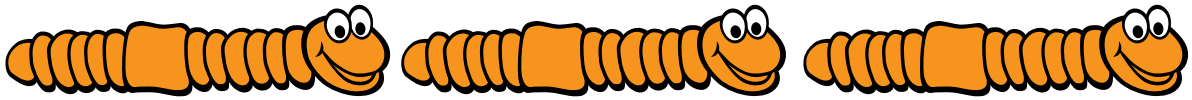

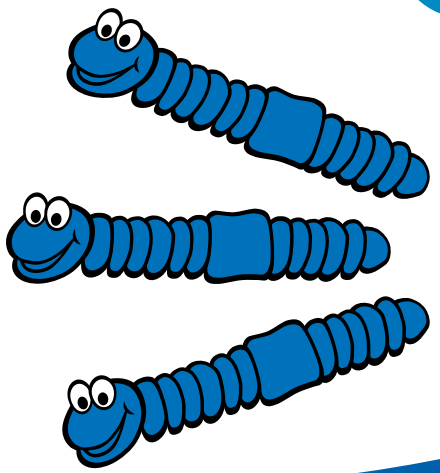

6

How many worms are in the orange group? How many worms are in the blue group?
Do the groups have the same number of worms? How do you know?

LEARNING RESOURCES®

www.LearningResources.com

© Learning Resources, Inc.

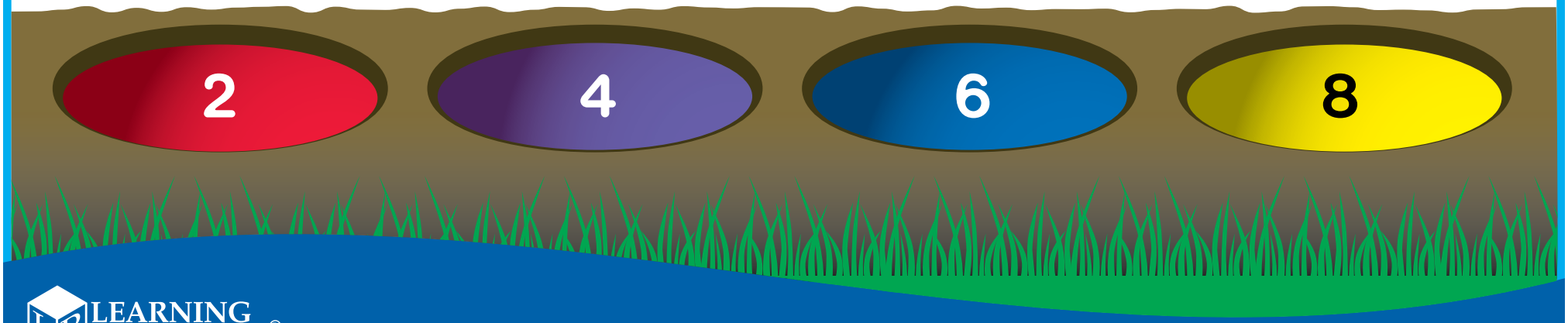

7

Say the number and color of each hole in the ground.
Match worms by number and color to each hole.
What do you notice about the number of worms in each group?

LEARNING RESOURCES®

www.LearningResources.com

© Learning Resources, Inc.

8

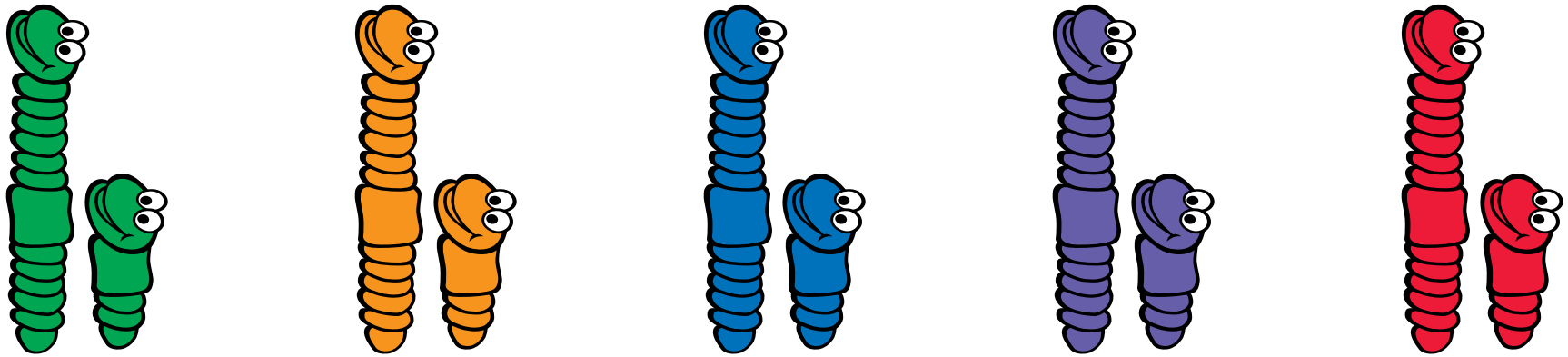

How many worms are there? Count them by twos.

LEARNING RESOURCES®

www.LearningResources.com

© Learning Resources, Inc.

9

Put these worms in order from shortest to longest

Hint: Start with 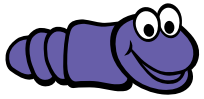 **.**

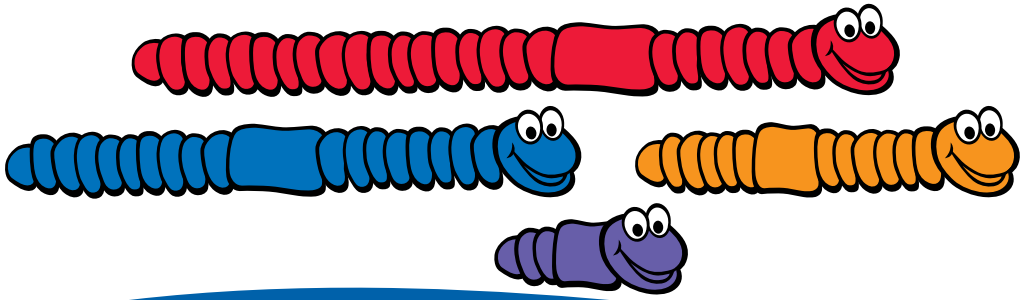

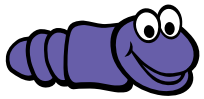

?

?

?

LEARNING RESOURCES®

www.LearningResources.com

© Learning Resources, Inc.

10

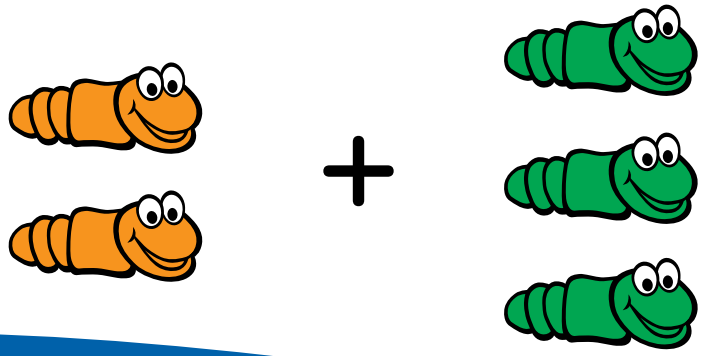

How many short worms do you have in all?
Can you make other addition sentences that equal this answer?

+ = ?

LEARNING RESOURCES®

www.LearningResources.com

© Learning Resources, Inc.